Name _____ Date _____ Period _____

CELL TRANSPORT REVIEW

Cell transport – Movement of molecules in and out of the cell

Match the definition on the left with the term on the right.

1. _____ Large wastes or cell products are **released** from inside to outside a cell
2. _____ Diffusion of ***water molecules*** through a selectively permeable membrane.
3. _____ The transport of particles which **requires the use of energy**
4. _____ A state reached when particles continue to move but in *equal amounts* in and out of the cell.
5. _____ Large particles are surrounded by the membrane and **taken into the cell**.
6. _____ Movement of any particles from an area of ***higher*** concentration to one of ***lower*** concentration, with the concentration gradient.
7. _____ The transport of particles which **does not require energy**

a. Passive transport

b. Diffusion

c. Dynamic equilibrium

d. Exocytosis

e. Osmosis

f. Active transport

g. Endocytosis

Circle the word or phrase that best completes the statement or answers the question.

8. The structure most responsible for maintaining cell homeostasis is the
cytoplasm **cell wall** **mitochondria** **plasma membrane**

9. The plasma membrane (cell membrane) is made up of a(n)
cholesterol layer **enzyme layer** **phospholipid bilayer** **protein layer**

10. Which of the following is NOT a form of passive transport?
facilitated diffusion **diffusion** **endocytosis** **osmosis**

11. Diffusion continues until
equilibrium is reached **turgor pressure is reached** **one side has more**

12. If a cell is placed in salt water, ***water*** leaves the cell by
osmosis **diffusion** **active transport** **phagocytosis**

13. A cell moves particles from a region of *low concentration to a region of high concentration* by
facilitated diffusion **osmosis** **passive transport** **active transport**

For each scenario, answer the questions and draw an ARROW to illustrate the movement of molecules.

14.

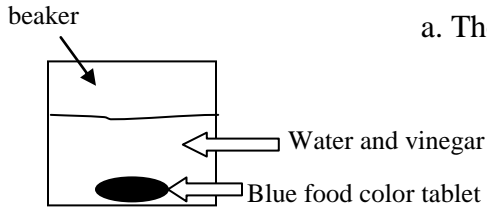

Easter egg coloring:

A blue food coloring tablet is placed in a cup of vinegar and water. After several seconds, the blue tablet will begin to dissolve and will eventually spread evenly throughout the liquid.

a. The blue dye is traveling from a _____ to a _____ concentration.

b. Identify the type of transport illustrated in this scenario:

c. Does this movement of particles require energy?

15.

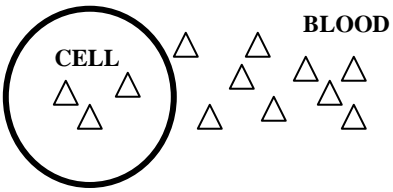

Following the digestion of food:

△ = glucose molecule

a. Where is the higher concentration of glucose – blood or cell? _____

b. Glucose travels through helper proteins in the cell membrane.
Identify this specific type of cell transport:

c. Is this active or passive transport? _____

d. Use an arrow to illustrate the movement of glucose molecules.

16.

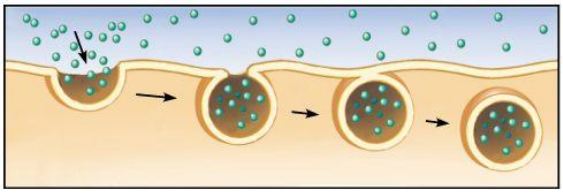

Movement of large particles *into the cell*:

a. Identify the specific type of transport being illustrated:

b. How are the molecules being moved?
_____ concentration → _____ concentration

c. Does this require energy? _____

17.

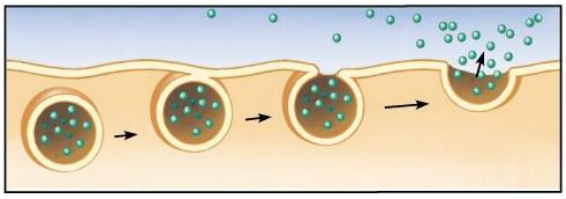

Movement of large particles *out of the cell*:

a. Identify the specific type of transport being illustrated:

b. Is this active or passive transport? _____

c. What type of substances would be moved in this way?

18. For the boxes seen below, do the calculations (each environment must equal 100%), draw an ARROW to illustrate the direction of water movement. State whether the solution is hypertonic, hypotonic, or isotonic.

OSMOSIS

25% H_2O
75% glucose

55% H_2O
45% glucose

____% H_2O
60% salt

30% H_2O
___% salt

_____% H_2O
80% oxygen

80% H_2O
___% oxygen

___% H_2O
100% Solute

95% H_2O
___% Solute

Water leaves cell.
Cell shrinks.
Hypertonic solution

55% H_2O
____% carbon dioxide

50% H_2O
___% carbon dioxide

100% H_2O
____% Solute

95% H_2O
3% Other
___% Solute

___% H_2O
88 % Solute

___% H_2O
10% Other
30% Solute

89% H_2O
____% Salt

80% H_2O
9% Other
___% Salt